Balika Vidyapith Lakhisarai (811311)

Class - IV Subject - MATHS

Date -10/05/2021

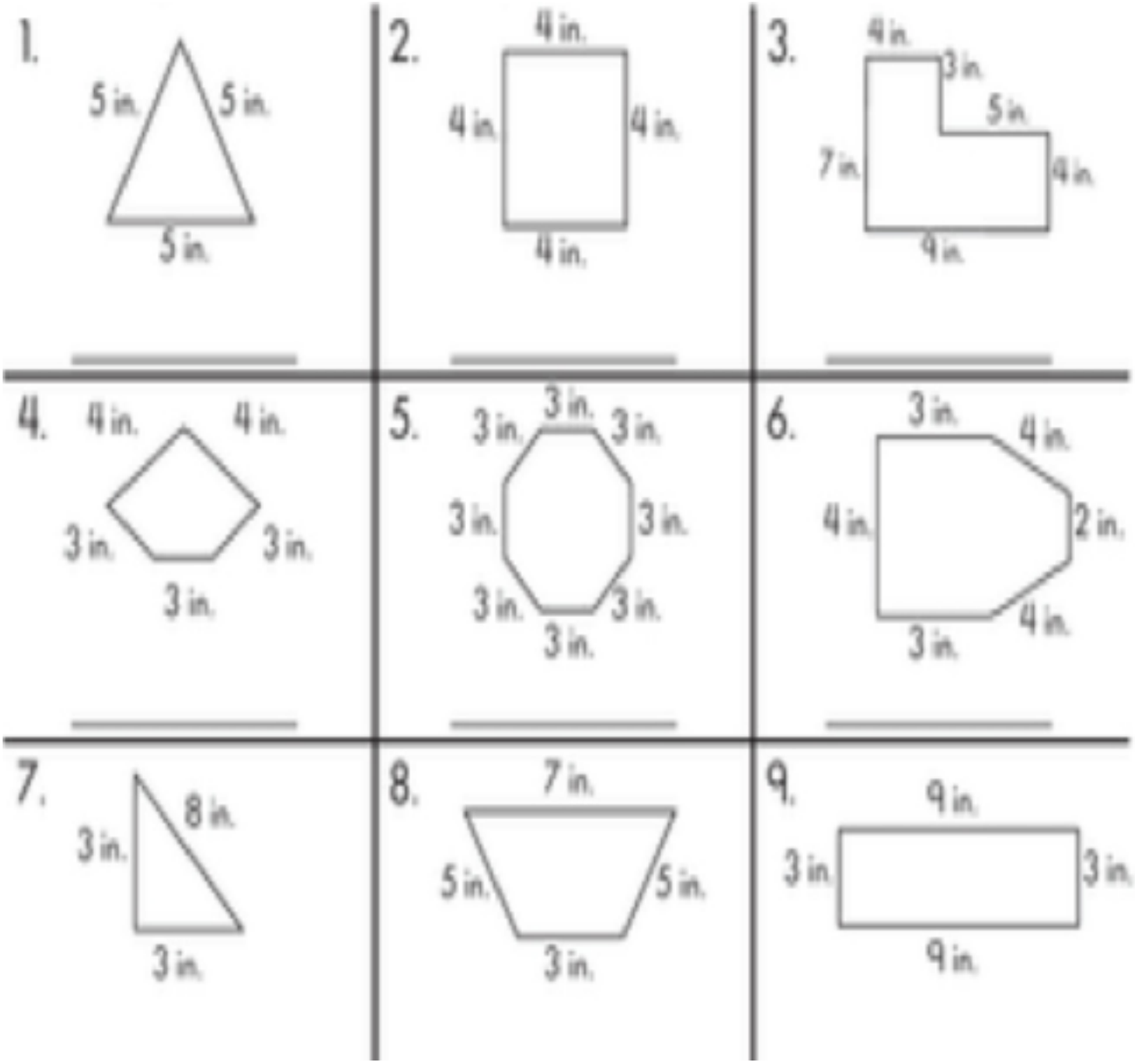

Q. Find the perimeter of the following geometrical shapes.

******. (Bikash kumar)